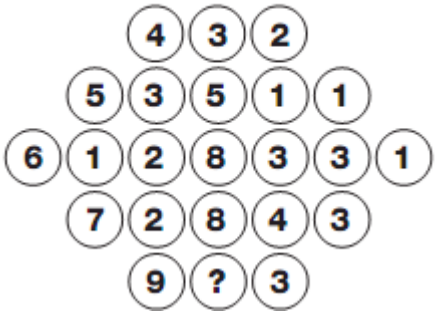

What number comes inside the circle?

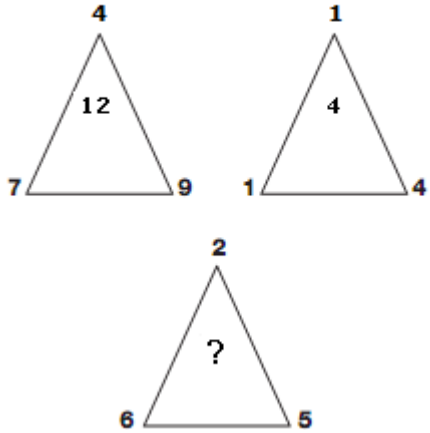

Which number replaces the question mark?

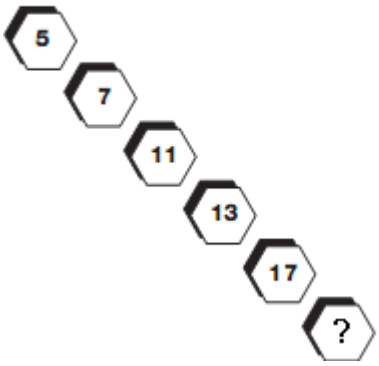

Which number completes the puzzle?

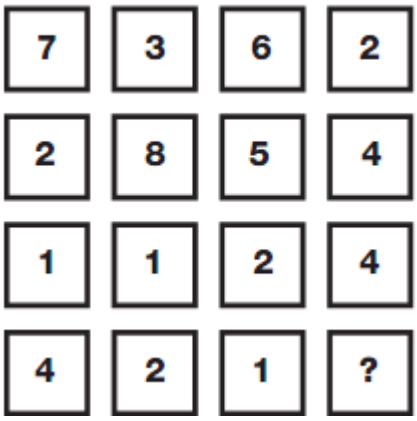

Which number replaces the question mark?

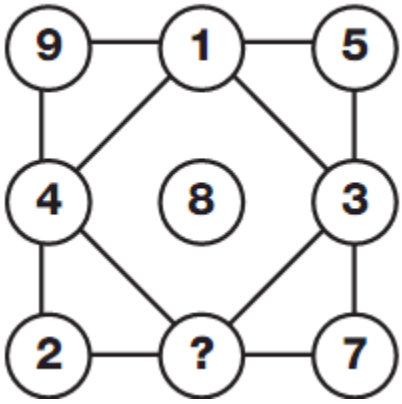

Which letter replaces the question mark?

Look at this series: 2, 1, (1/2), (1/4), ... What number should come next?

A. (1/3)

B. (1/8)

C. (2/8)

D. (1/16)

Look at this series: 7, 10, 8, 11, 9, 12, ... What number should come next?

A. 7

B. 10

C. 12

D. 13

Look at this series: 53, 53, 40, 40, 27, 27, ... What number should come next?

A. 12

B. 14

C. 27

D. 53

==========

Look at this series: 1.5, 2.3, 3.1, 3.9, ... What number should come next?

A. 4.2

B. 4.4

C. 4.7

D. 5.1

Each question has an underlined word followed by four answer choices. You will choose the word that is a necessary part of the underlined word.

1. <u>harvest</u>

A. autumn

B. stockpile

C. tractor

D. crop

<u>desert</u>

A. cactus

B. arid

C. oasis

D. flat

=

Advance logical reasoning

1.

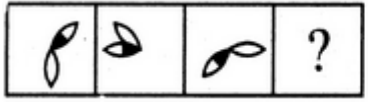

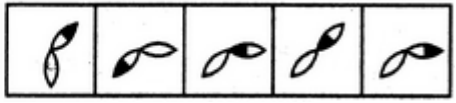

Select a suitable figure from the Answer Figures that would replace the question mark (?).

Problem Figures:

(A) (B) (C) (D)

Answer Figures:

(1) (2) (3) (4) (5)

1
2
3
4
5

2.

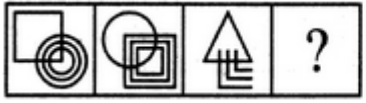

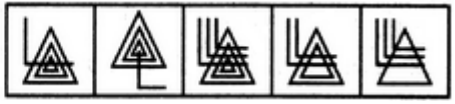

Select a suitable figure from the Answer Figures that would replace the question mark (?).

Problem Figures:

(A) (B) (C) (D)

Answer Figures:

(1) (2) (3) (4) (5)

1
2
3
4
5

3.

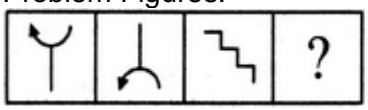

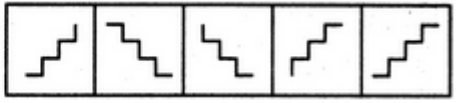

Select a suitable figure from the Answer Figures that would replace the question mark (?).

Problem Figures:

(A) (B) (C) (D)

Answer Figures:

(1) (2) (3) (4) (5)

1
2
3
4
5

4.
Select a suitable figure from the Answer Figures that would replace the question mark (?).

Problem Figures: Answer Figures:

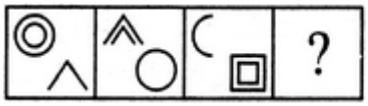

(A) (B) (C) (D)

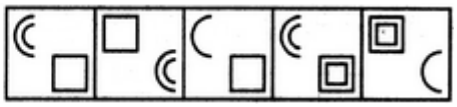

(1) (2) (3) (4) (5)

1
2
3
4
5

5.

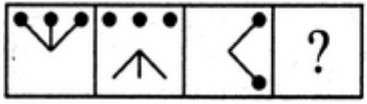

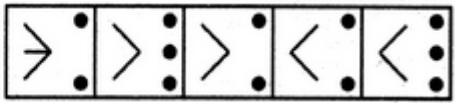

Select a suitable figure from the Answer Figures that would replace the question mark (?).

Problem Figures:

(A) (B) (C) (D)

Answer Figures:

(1) (2) (3) (4) (5)

1
2
3
4
5

Water images questions

Choose the alternative which is closely resembles the water-image of the given combination.

NUCLEAR

(1) 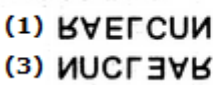
(2) 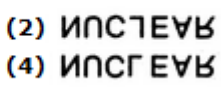
(3)
(4)

1
2
3
4

2.
Choose the alternative which is closely resembles the water-image of the given combination.

bridge

(1) 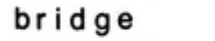
(2)
(3) 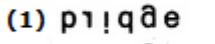
(4) 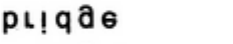

1
2
3
4

3.
Choose the alternative which is closely resembles the water-image of the given combination.

GR98AP76ES

(1) 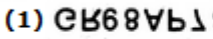
(2) 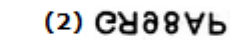
(3) 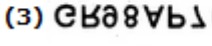
(4) 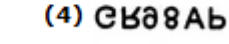

1
2
3
4

4.
Choose the alternative which is closely resembles the water-image of the given combination.

A1M3b

(1) 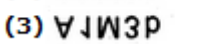
(2) 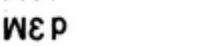
(3)
(4)

1
2
3

4

5.
Choose the alternative which is closely resembles the water-image of the given combination.

E8t4e9C

(1) 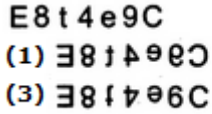
(2) 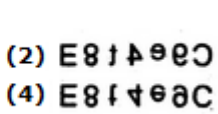
(3)
(4)

1
2
3
4